INDIAN SCHOOL NIZWA - WORKSHEET

MATHEMATICS

CH:5 - Shapes and Designs

Name: _____ Date:_____ Class: III Sec: ___

1. Name these shapes and colour them.

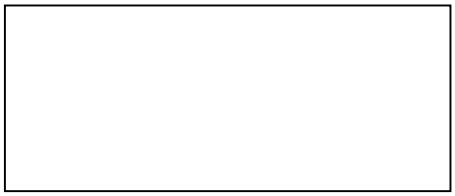

_____

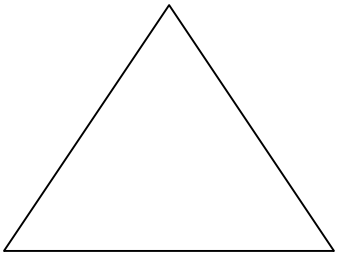

_____

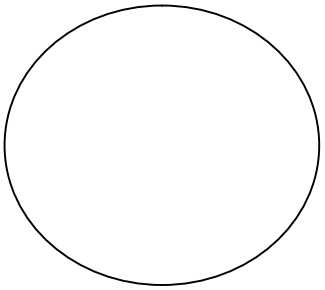

_____

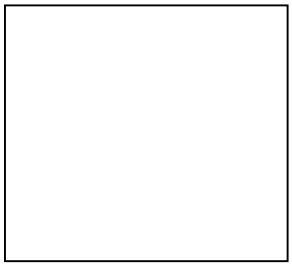

_____

2.

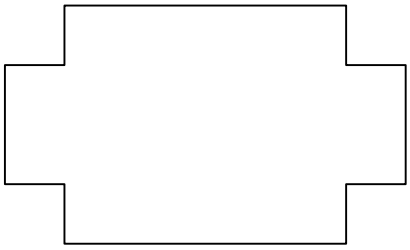

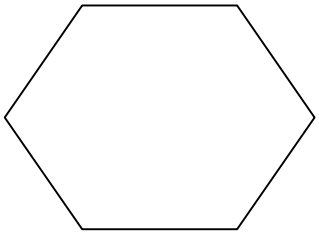

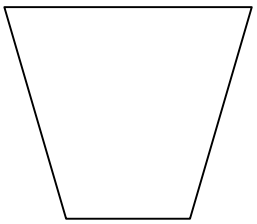

Count the number of Edges and Corners in these figures.

Edges = _____

Corners = _____

Edges = _____

Corners = _____

Edges = _____

Corners = _____

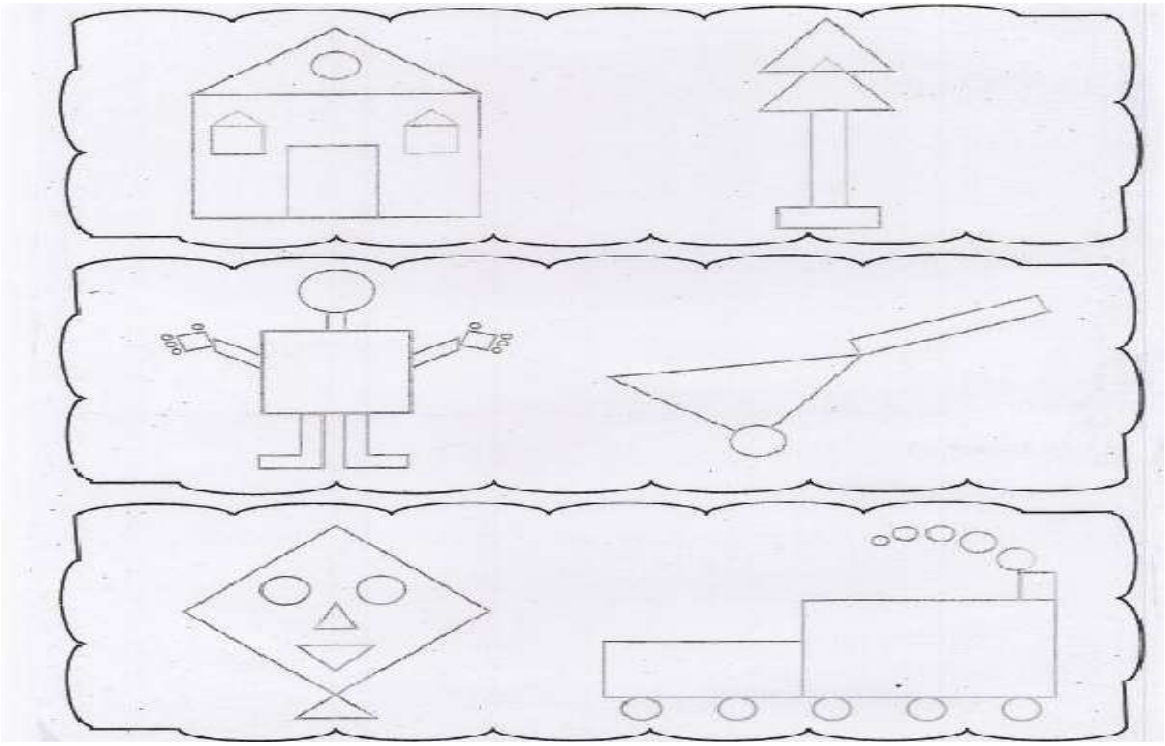

3 Colour the Squares_Red, Circles_Blue, Rectangles_Yellow and Triangles_Green in the pictures below.

4.

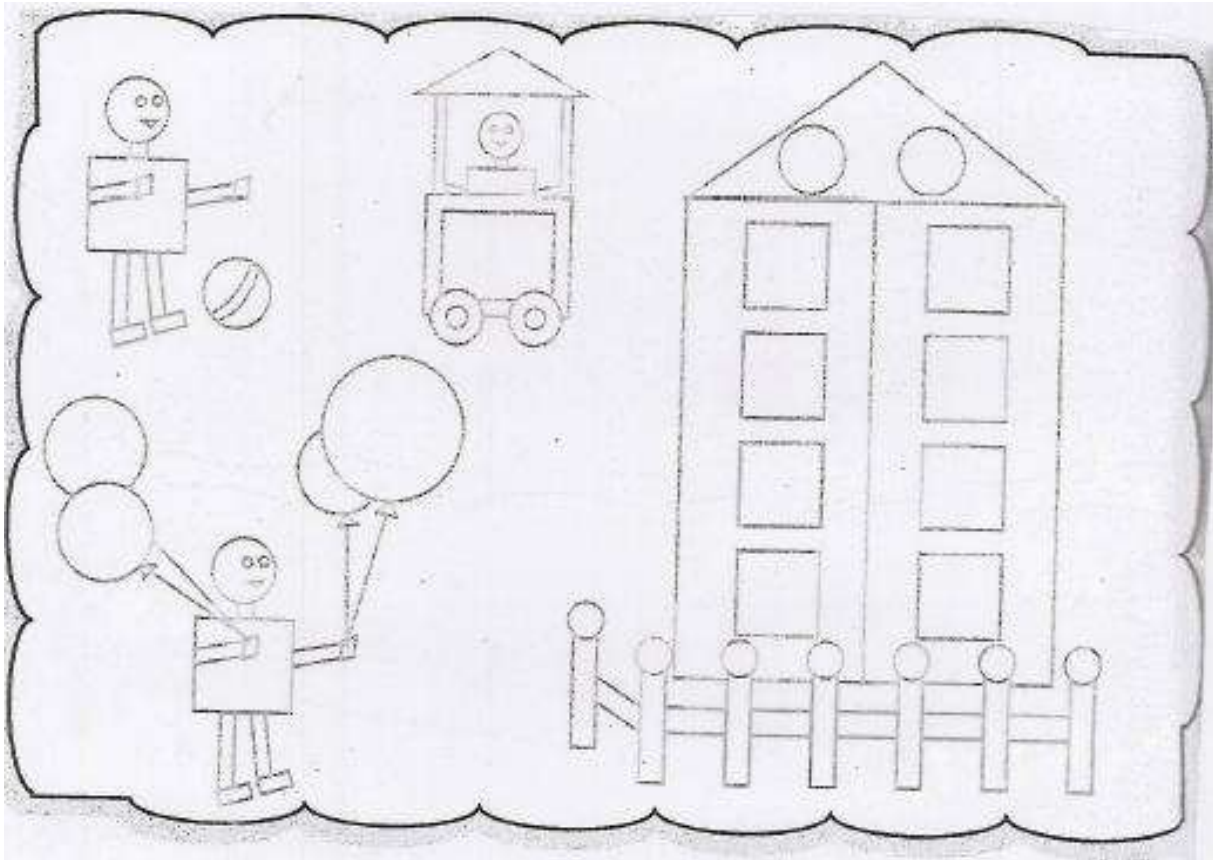

Count the number of squares, rectangles, triangles and circles in the following picture.

Number of ▭ = _____

Number of ○ = _____

Number of △ = _____

Number of ▭ = _____